Name: _____

Solid Figures

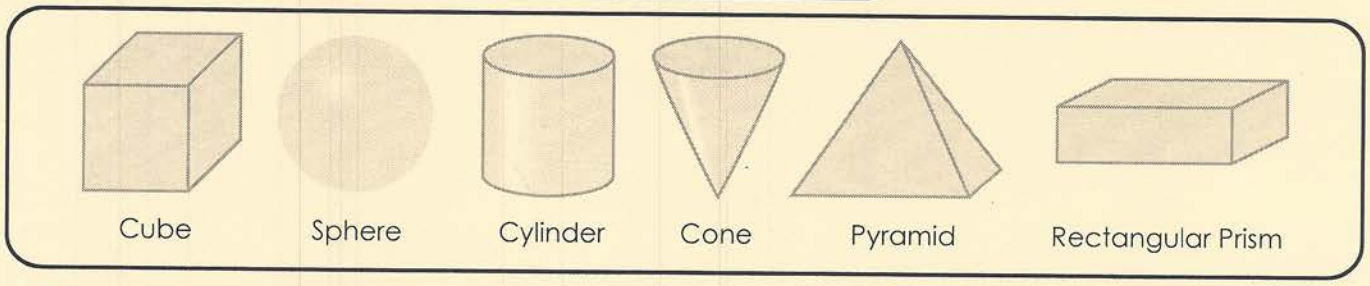

Write the name of the solid figure that each object looks like.

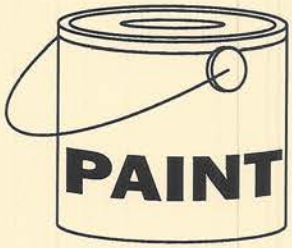

_____

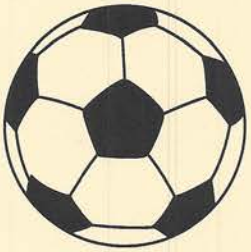

_____

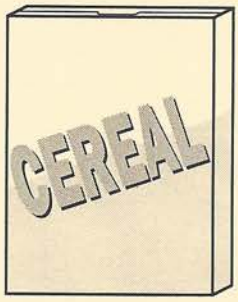

_____

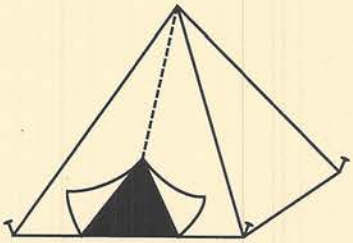

_____

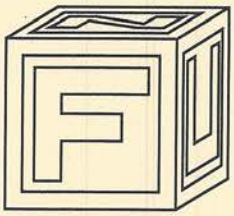

_____

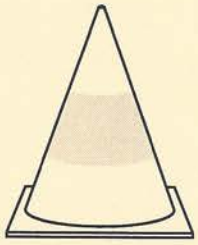

_____

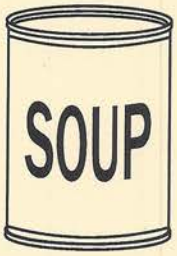

_____

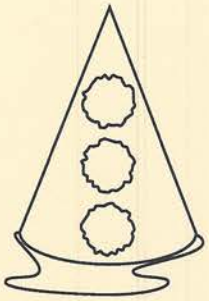

_____

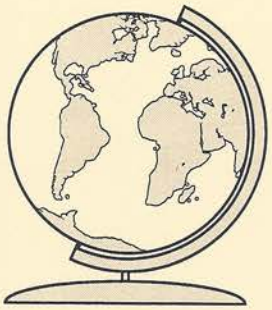

_____

ANSWER KEY

Solid Figures

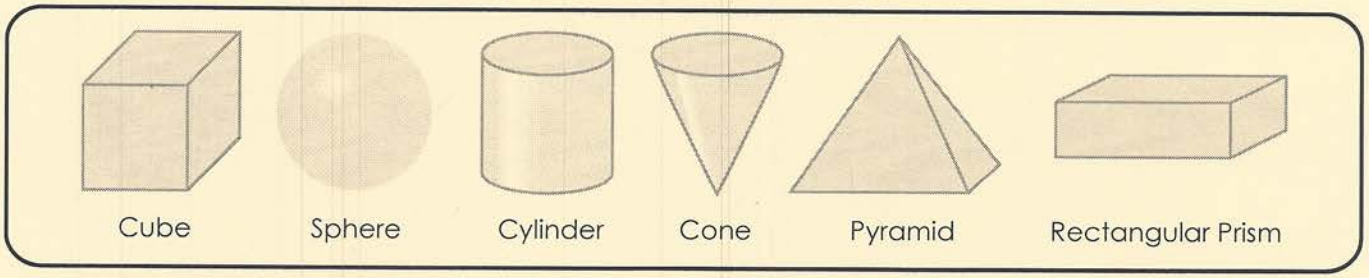

Write the name of the solid figure that each object looks like.

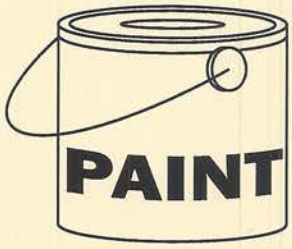

CYLINDER

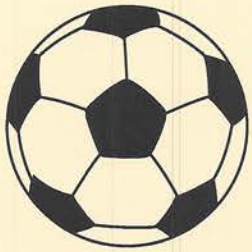

SPHERE

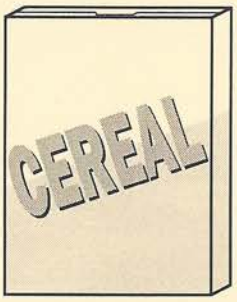

RECTANGULAR PRISM

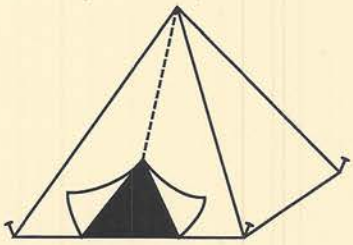

PYRAMID

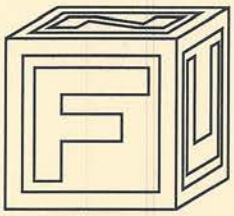

CUBE

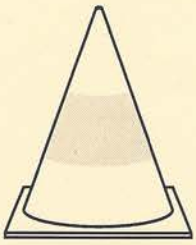

CONE

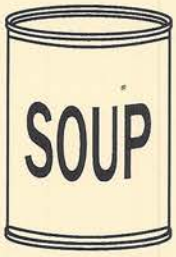

CYLINDER

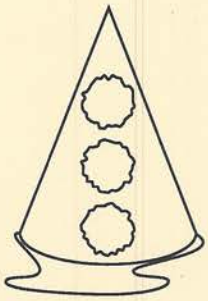

CONE

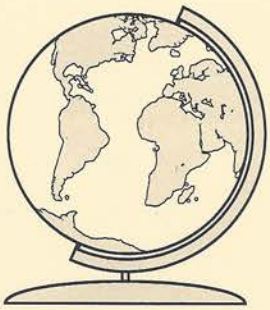

SPHERE